Name: _____ Primary 5-a-day Bronze

23rd March

$\frac{1}{2}$ of 24

$55 + 26$

How many days are there in August?

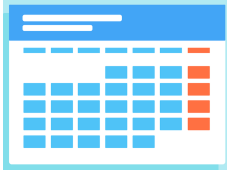

Work out the missing number

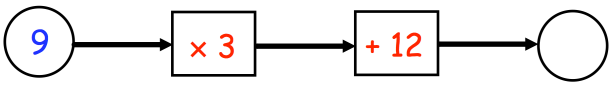

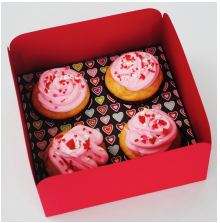

Erin needs 30 cupcakes

There are four cupcakes in a box.

How many boxes does Erin need to buy?

© Corbettmaths 2017